Classwork 5-11-2020

Today we will practice naming numbers and deciding how many tens and how many ones are in those numbers. Then we will work on our flashcards for a few minutes.

Good Morning from Mrs. Cronin

Lesson Plans: **5**/8/2020

Where To Find Your Work: https://lynncronin.weebly.com/first-grade-math.html

Learning Objectives: Today we will practice naming numbers and deciding how many tens and how many ones are in those numbers. Then we will work on our flashcards for a few minutes.

Learning Activities: PowerPoint presentation and flashcards.

How I will see/check your work: please email me to tell me how it went!

How We Communicate: lcronin@wtps.org or 856-857-7707

MA.1.OA.A.2, MA.1.OA.C, MA.1.OA.D.7, MA.1.NBT.B.2, MA.1.NBT.B.2b, MA.1.NBT.C -3, MA.1.G.A.2 , MA.1.G.A.3

Yesterday we were in school for 153 days.

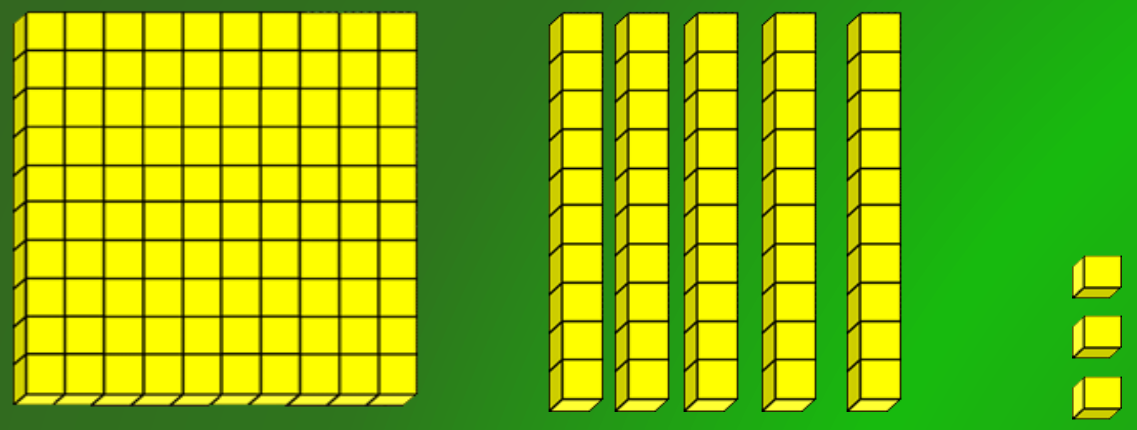

1 5 3

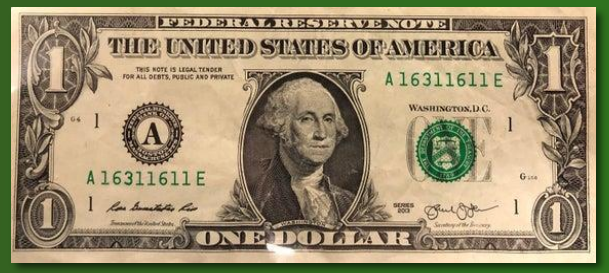

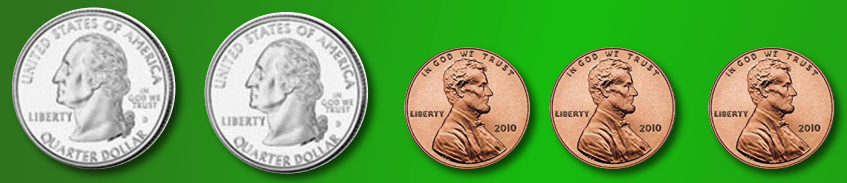

Ask if we have enough pennies to trade for a nickel yet.

Ask him to show you how he counted the blocks!

Today is 154

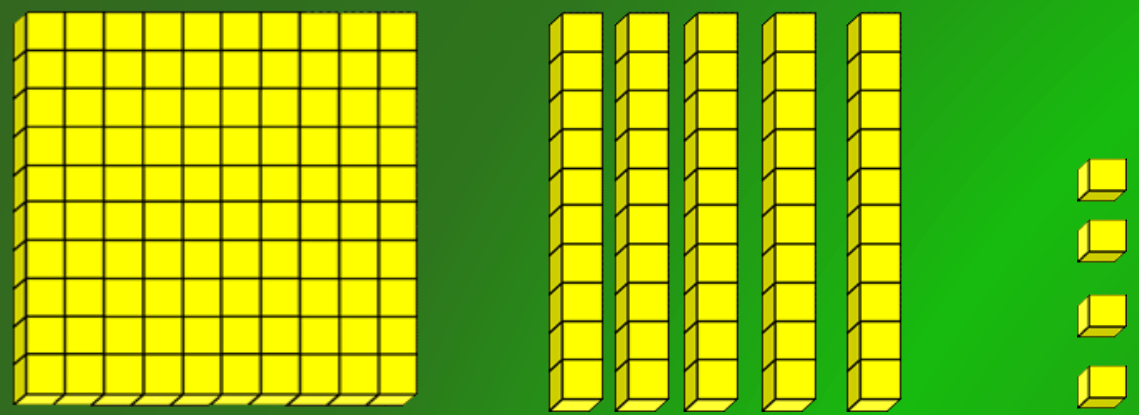

1 5 4

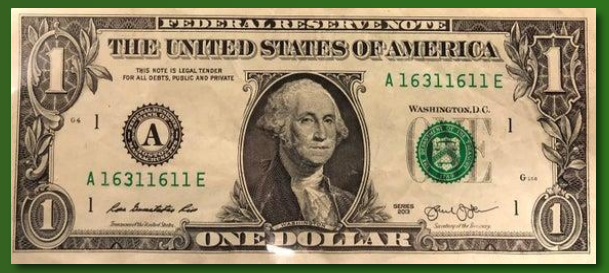

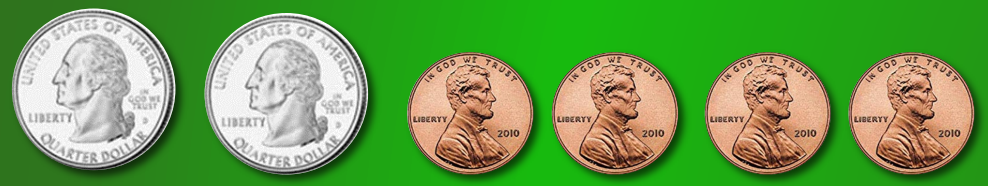

Ask if we have enough pennies to trade for a nickel yet.

Ask him to show you how he counted the blocks!

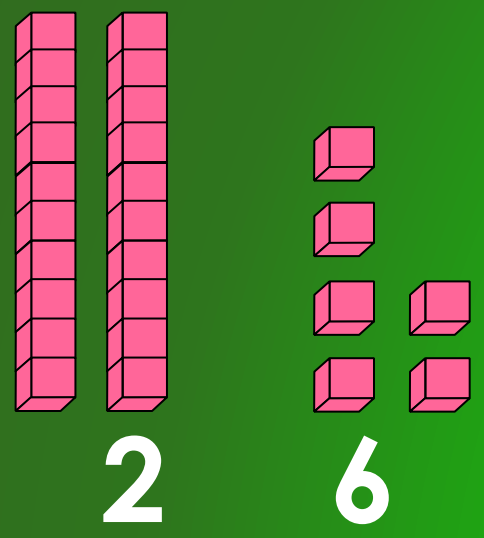

Let's start the countdown!

Today we have been in school for 154 days, so we have 26 days left!

This page will start getting smaller!

Ask if we have enough pennies to trade for a nickel yet.

Ask him to show you how he counted the blocks!

Tell someone what number this is

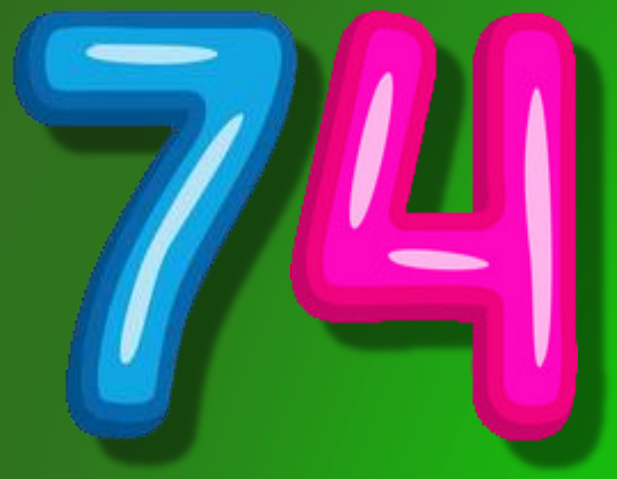

Sometimes its hard to say a number. The teen numbers are especially hard!

How many tens and ones are in this number?

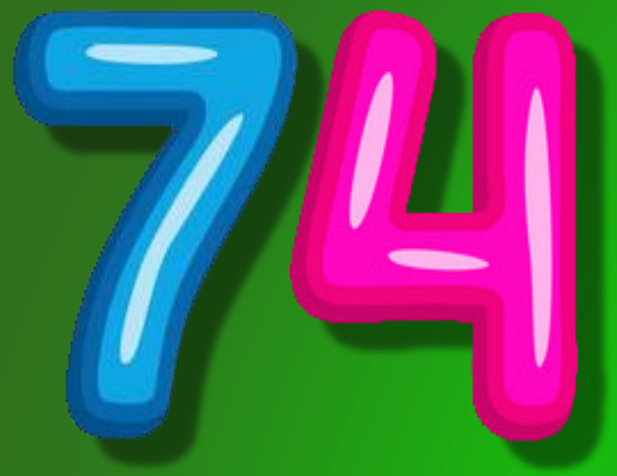

Sometimes its hard to say a number. The teen numbers are especially hard!

There are 7 tens and 4 ones!

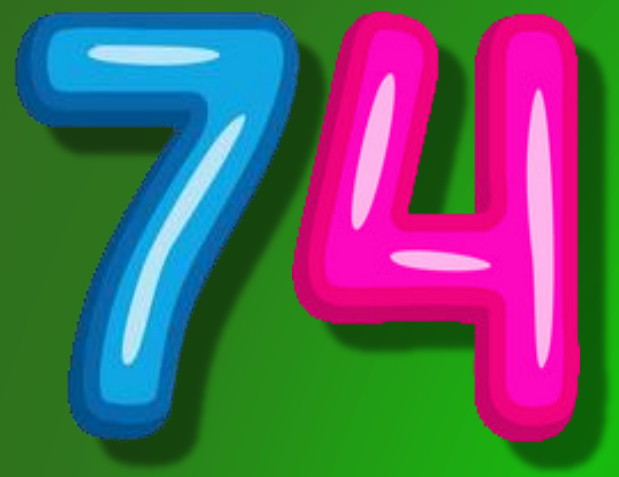

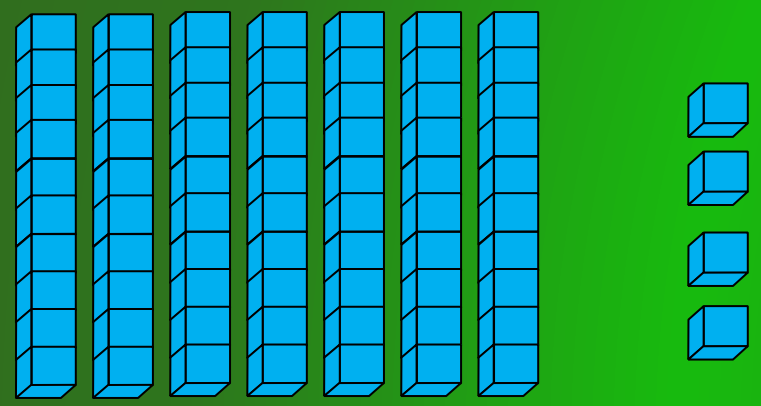

Sometimes its hard to say a number. The teen numbers are especially hard!

What is this number?

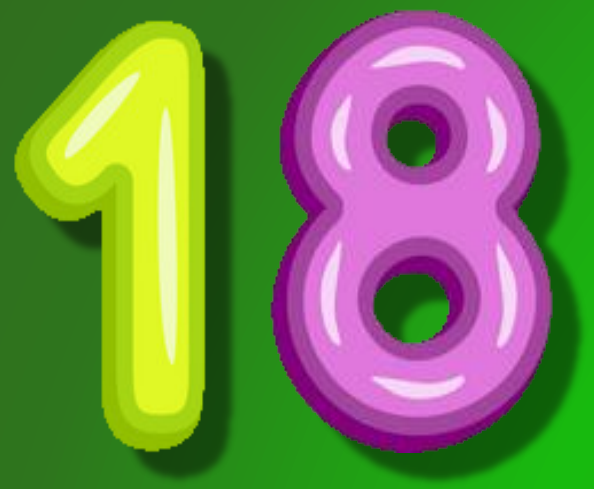

Sometimes its hard to say a number. The teen numbers are especially hard!

How many tens and ones are in this number?

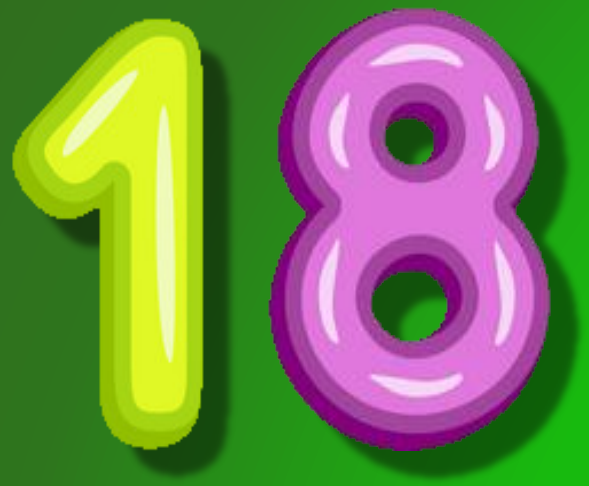

Sometimes its hard to say a number. The teen numbers are especially hard!

Yes! There is 1 ten and 8 ones

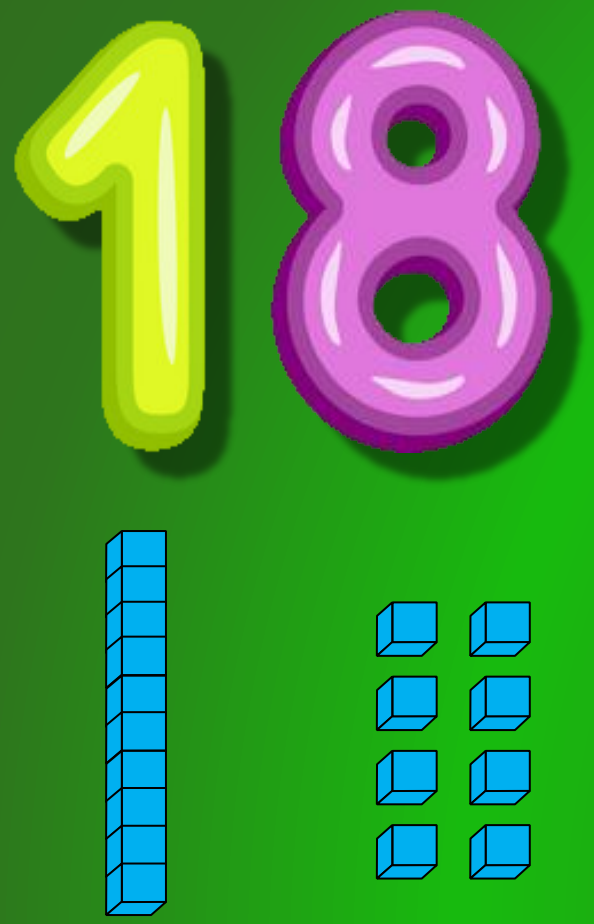

Sometimes its hard to say a number. The teen numbers are especially hard!

What is this number?

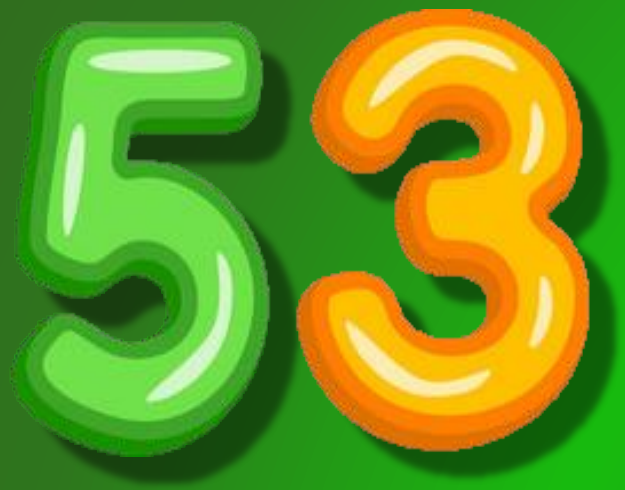

Sometimes its hard to say a number. The teen numbers are especially hard!

How many tens and ones are in this number?

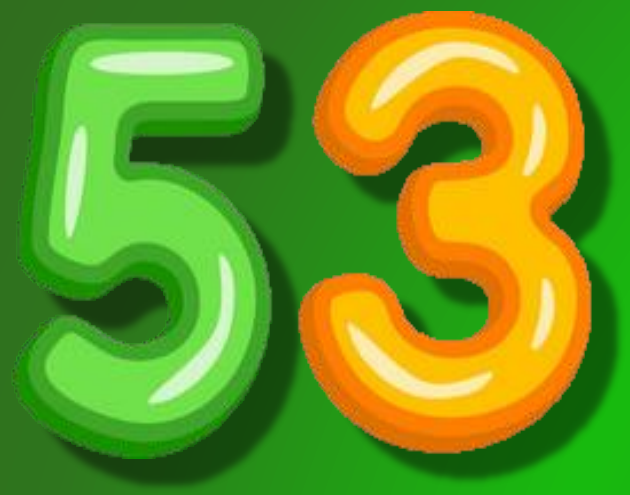

Sometimes its hard to say a number. The teen numbers are especially hard!

There are 5 tens and 3 ones

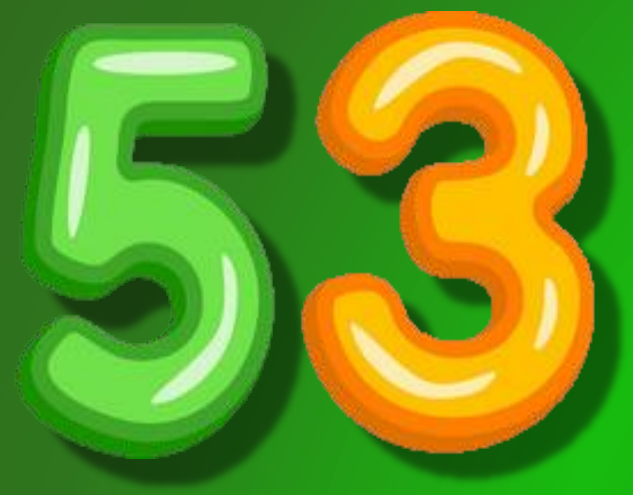

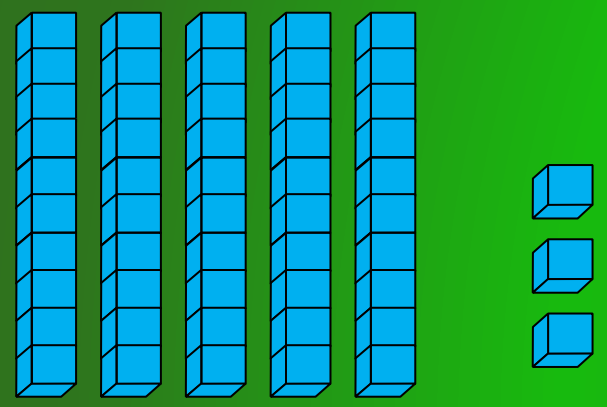

Sometimes its hard to say a number. The teen numbers are especially hard!

Count these quarters

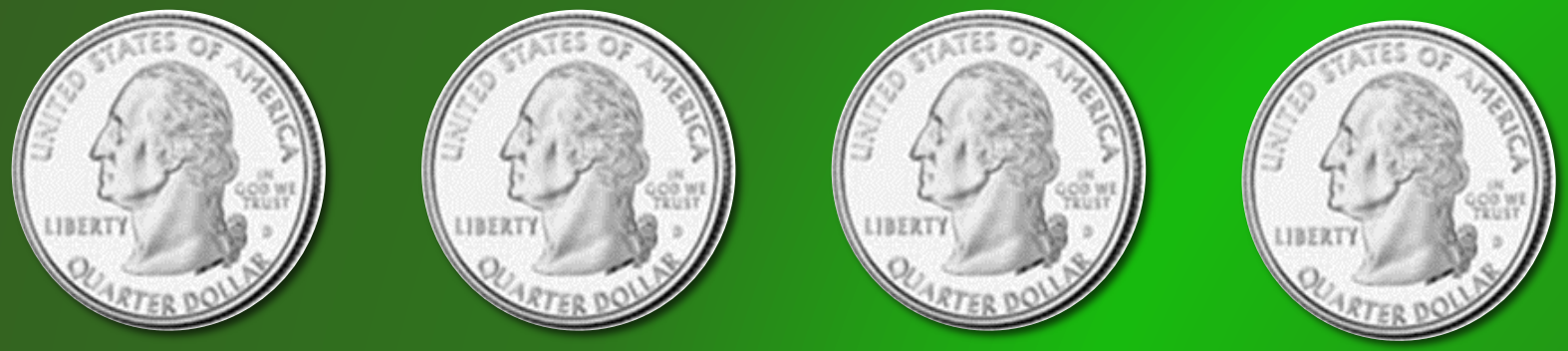

Subtraction is hard.
Let me know if he is having too hard a time on this!

Count these quarters

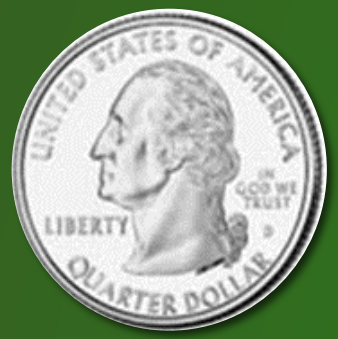

25

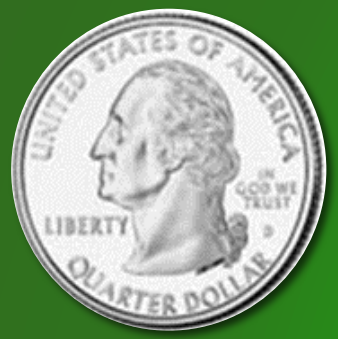

50

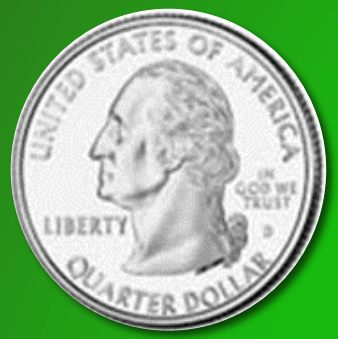

75

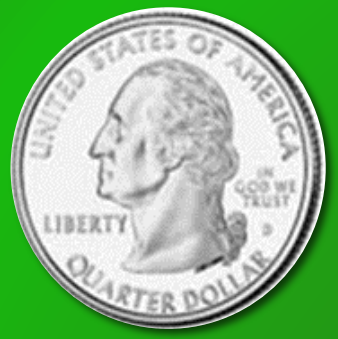

100

Subtraction is hard.
Let me know if he is having too hard a time on this!

Dimes are worth 10 cents.
Count these dimes!

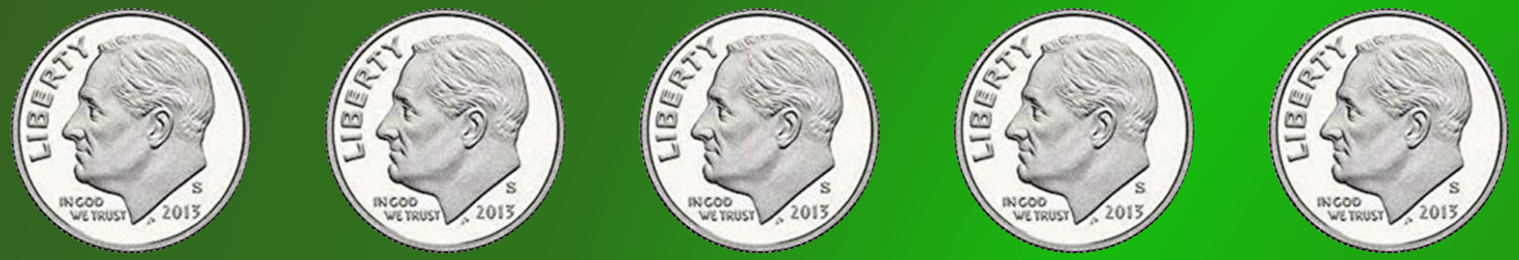

Subtraction is hard.
Let me know if he is having too hard a time on this!

Dimes are worth 10 cents.
Count these dimes!

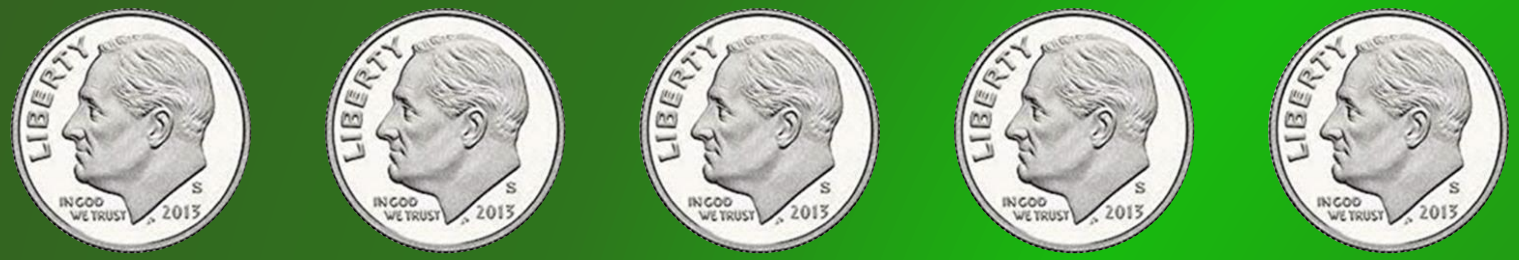

10 20 30 40 50

Subtraction is hard.
Let me know if he is having too hard a time on this!

What coin is this?

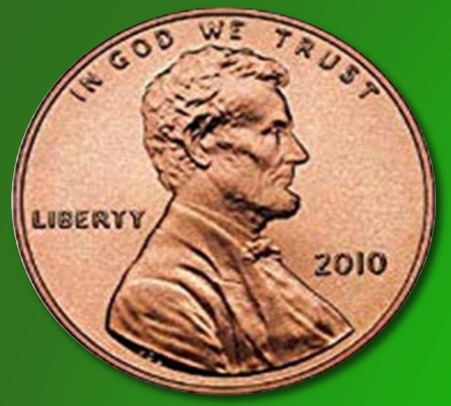

How much is it worth?

Subtraction is hard.
Let me know if he is having too hard a time on this!

It’s a penny it is worth 1 cent

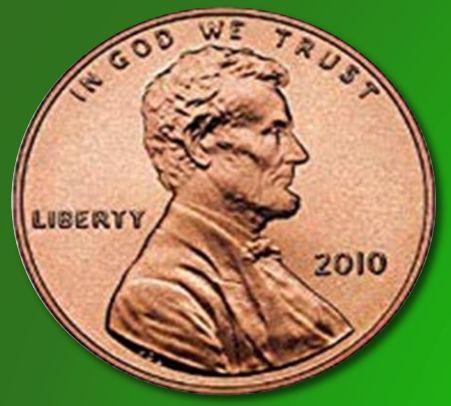

Penny

5¢

Subtraction is hard.
Let me know if he is having too hard a time on this!

What coin is this?

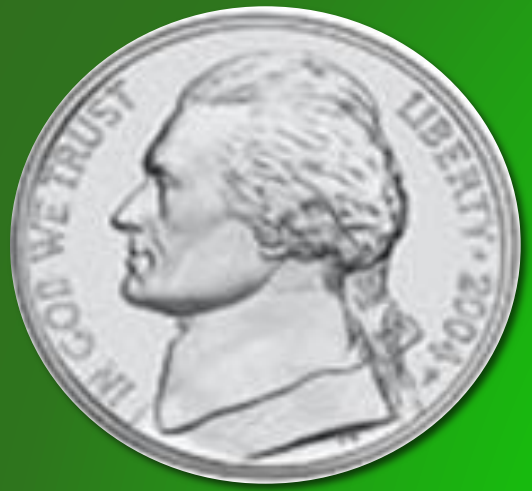

Subtraction is hard.
Let me know if he is having too hard a time on this!

What coin is this?

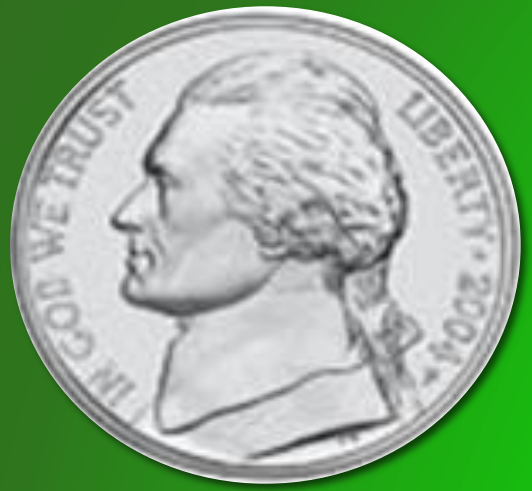

Nickel

5¢

Subtraction is hard.
Let me know if he is having too hard a time on this!

Tomorrow we will work with shapes again.

Nice job today buddy!

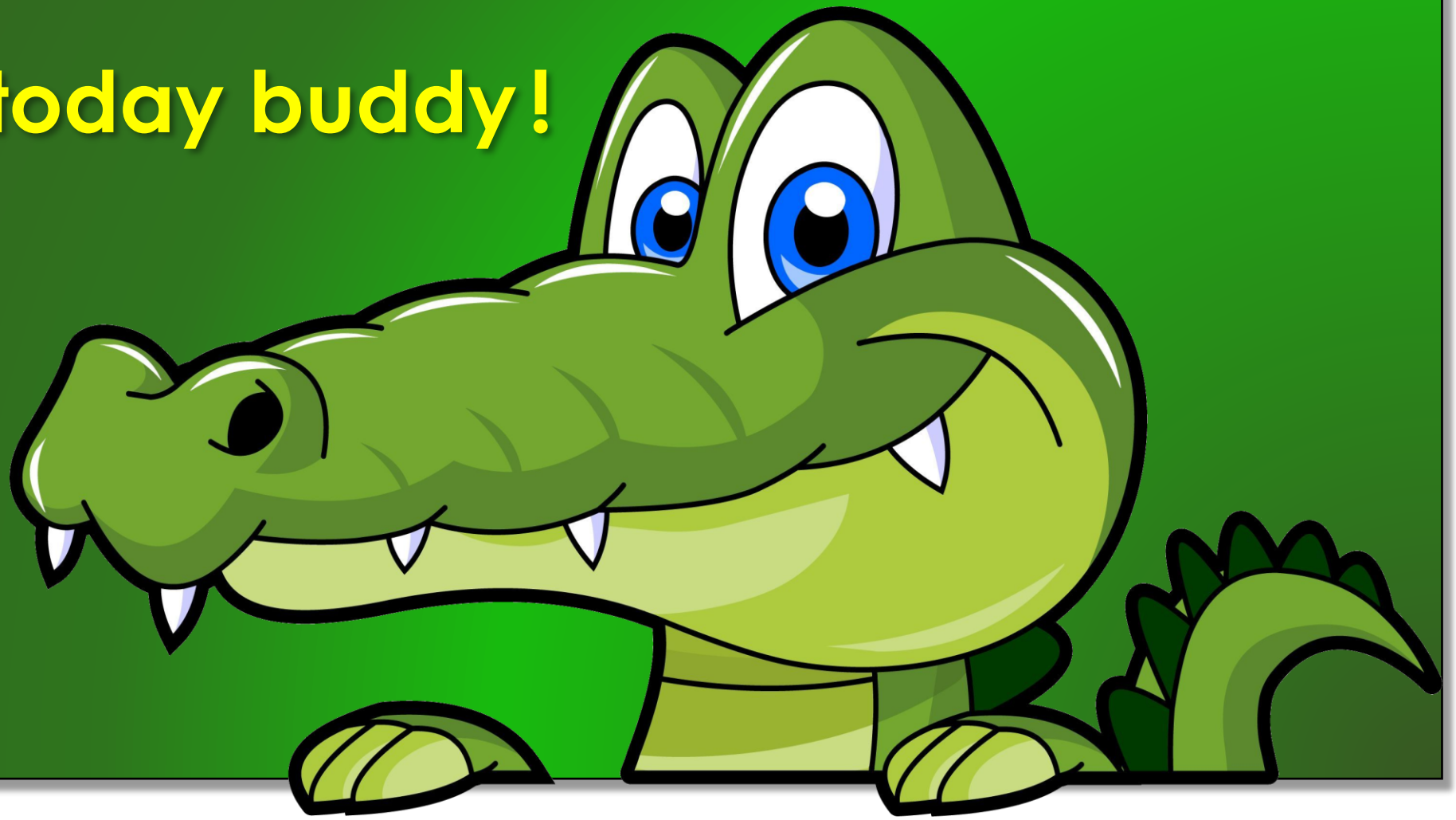

Please complete flashcards.

Let me know how this is going.

lcronin@wtps.org

or cell phone:

856-857-7707