Classwork 3-26-20

Shapes 2

Did you learn your new shape names?

Good morning and hello Third Graders from Mrs. Cronin!
Today is Wednesday 3/26/2020

Where To Find Your Work: https://lynncronin.weebly.com/

Learning Objectives: Today we will review our shapes

Learning Activities: PowerPoint

How I will see/check your work: Email me!!

How We Communicate: email lcronin@wtps.org

MA.3.G.A.1 , MA.3.OA.C

Let’s make sure we know those shapes!

Write down the names of the shapes and send them to me.

Take a picture and email it or send it to my phone

Let's review!

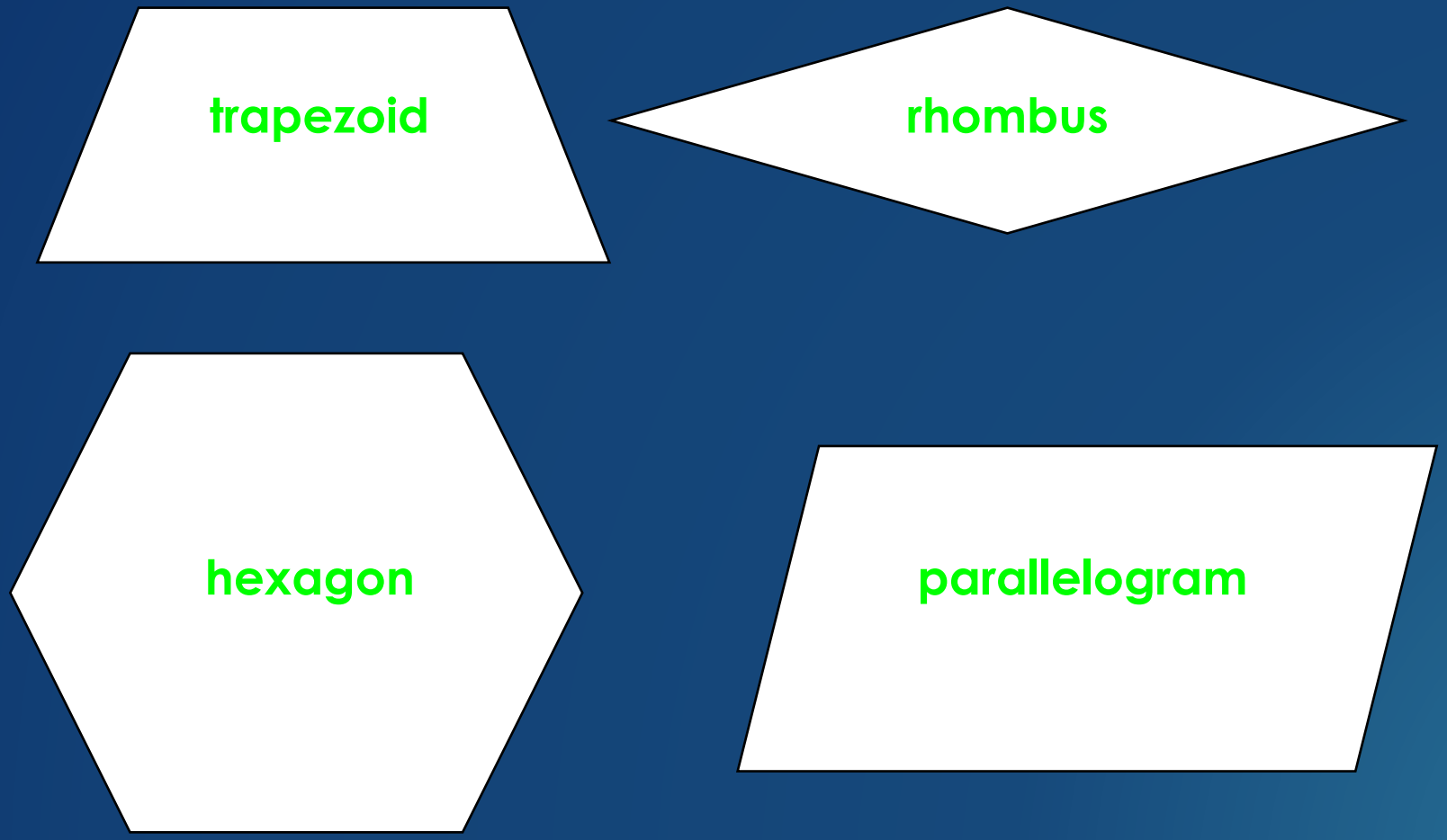

2-

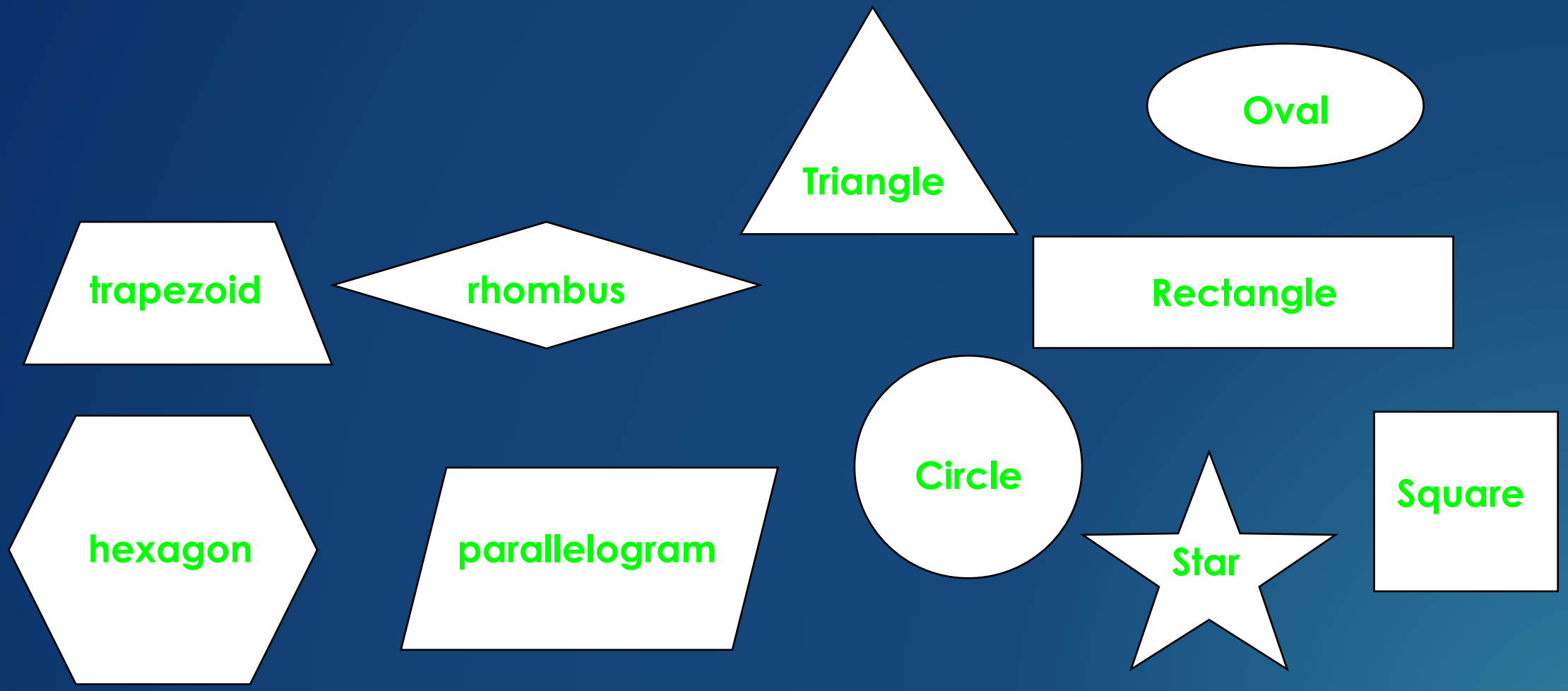

D (two dimensional) shapes are FLAT

What is this?

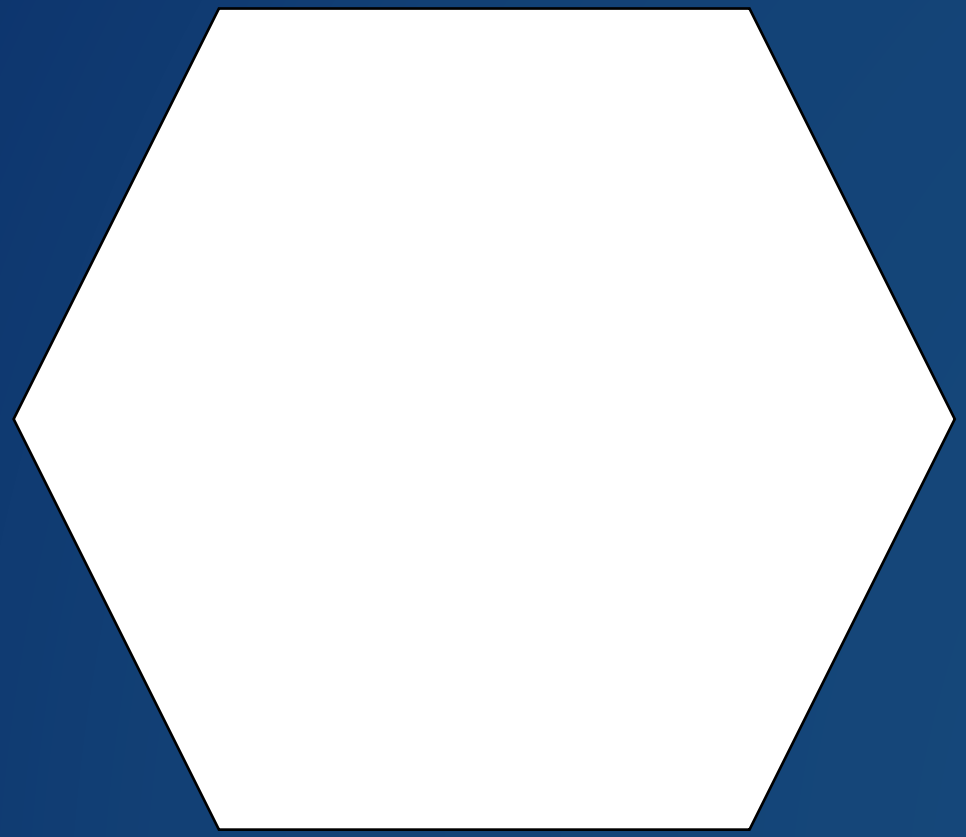

Draw the shape and label it – then send the pics to me!

A 2-D shape that has

Six straight sides.

It has six corners

What is this?

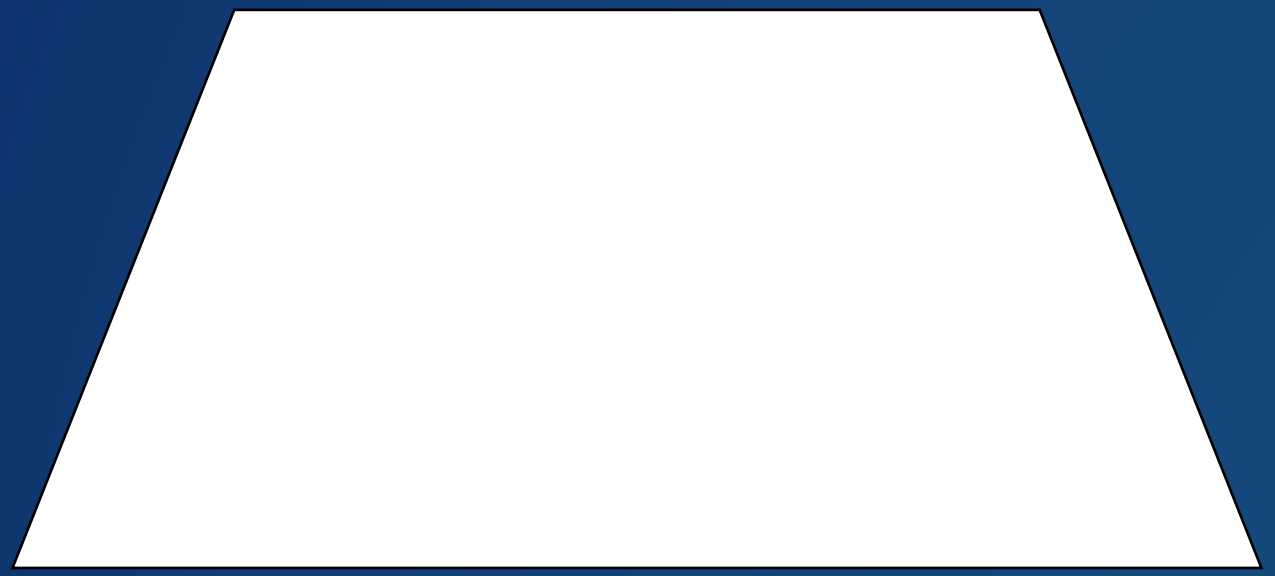

Draw the shape and label it – then send the pics to me!

A 2-D shape that has

Four straight sides.

Two of it's sides are parallel to each other.

The other two are NOT parallel

What is this?

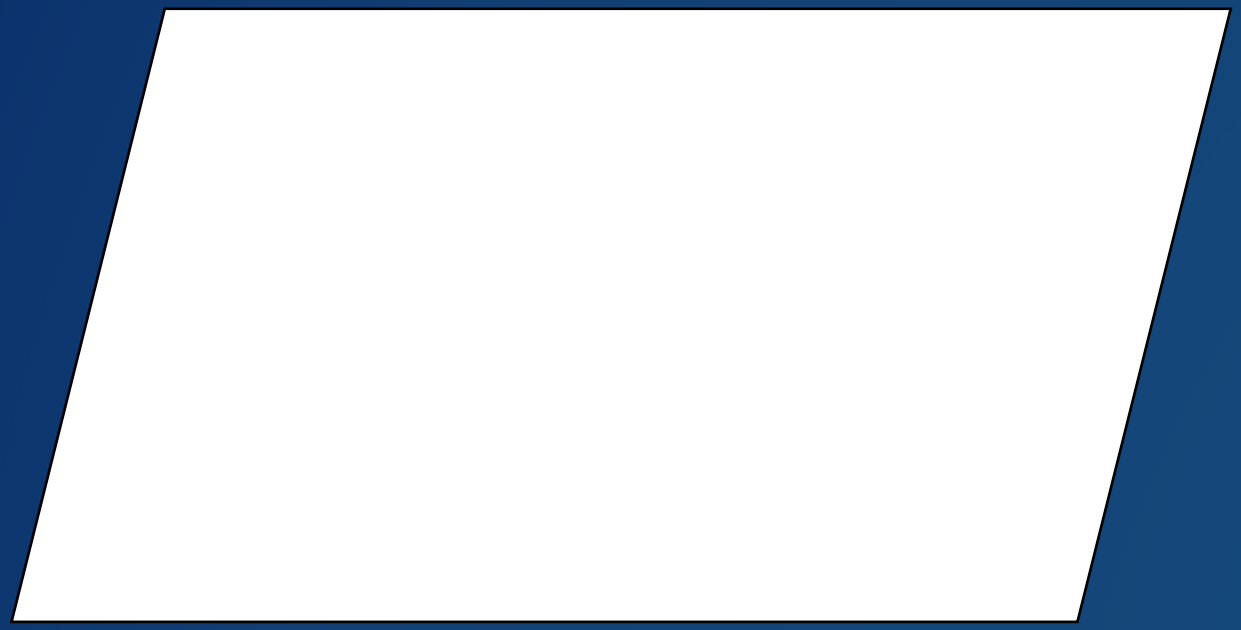

Draw the shape and label it – then send the pics to me!

A 2-D shape that has

Four straight sides.

Two pairs of of it's sides are parallel to each other.

Its 'kinda like a rectangle that has been shifted

What is this?

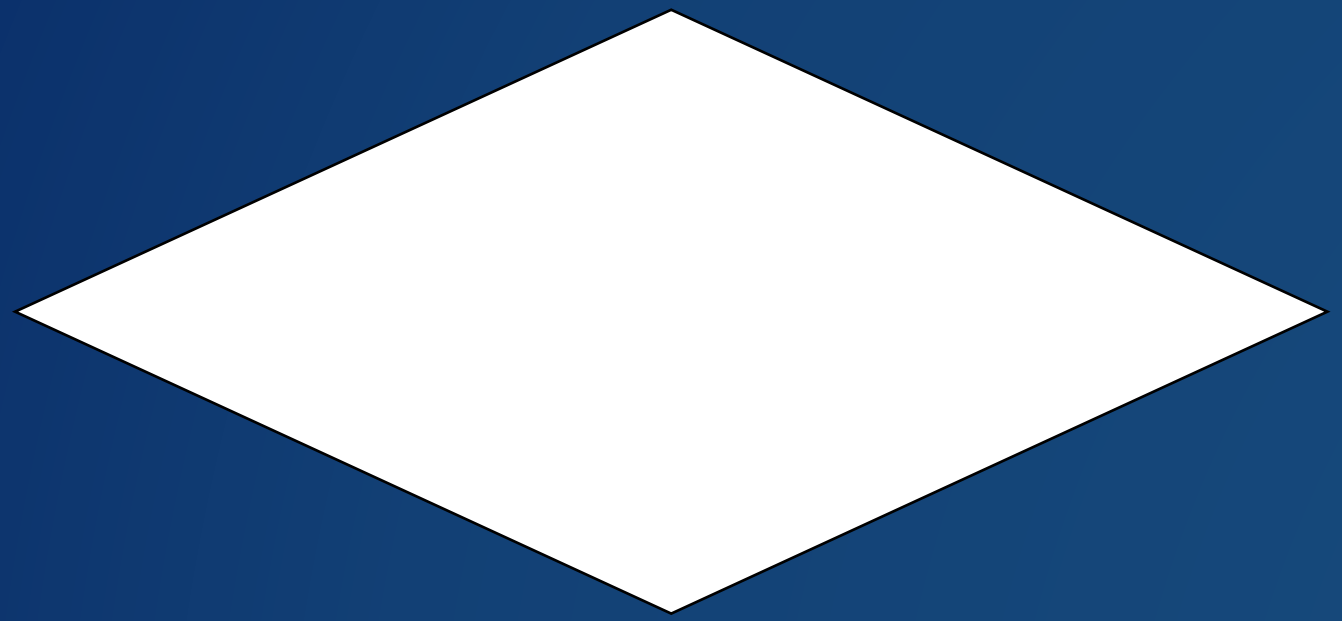

Draw the shape and label it – then send the pics to me!

A 2-D shape that has

Four straight sides.

Two pairs of of it's sides are parallel to each other.

But it is shaped like a diamond.

Do you know this?

email me!! with your shape name anwers!

lcronin@wtps.org